NAME _____ DATE _____ PERIOD _____

# 5 Chapter 5 Test, Form 2A

SCORE _____

Assessment

***Write the letter for the correct answer in the blank at the right of each question.***

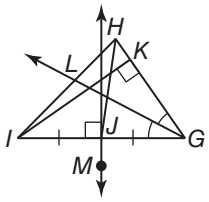

**For Questions 1–4, refer to the figure.**

**1.** Name an angle bisector.
**A** $\overline{KI}$ **B** $\overrightarrow{GL}$ **C** $\overleftrightarrow{JM}$ **D** $\overline{HJ}$ **1.** _____

**2.** Name a median.
**F** $\overline{KI}$ **G** $\overrightarrow{GL}$ **H** $\overleftrightarrow{JM}$ **J** $\overline{HJ}$ **2.** _____

**3.** Name an altitude.
**A** $\overline{KI}$ **B** $\overrightarrow{GL}$ **C** $\overleftrightarrow{JM}$ **D** $\overline{HJ}$ **3.** _____

**4.** Name a perpendicular bisector.
**F** $\overline{KI}$ **G** $\overrightarrow{GL}$ **H** $\overleftrightarrow{JM}$ **J** $\overline{HJ}$ **4.** _____

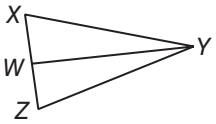

**For Questions 5–7, refer to the figure to determine which is a true statement for the given information.**

**5.** $\overline{YW}$ is an angle bisector.
**A** $\angle YWZ$ is a right angle. **C** $XW = WZ$
**B** $\angle XYW \cong \angle ZYW$ **D** $XY = ZY$ **5.** _____

**6.** $\overline{YW}$ is an altitude.
**F** $\angle YWZ$ is a right angle. **H** $XW = WZ$
**G** $\angle XYW \cong \angle ZYW$ **J** $XY = ZY$ **6.** _____

**7.** $\overline{YW}$ is a median.
**A** $\angle YWZ$ is a right angle. **C** $XW = WZ$
**B** $\angle XYW \cong \angle ZYW$ **D** $XY = ZY$ **7.** _____

**8.**

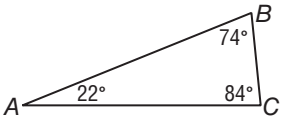

Name the longest side of $\triangle ABC$.
**F** $\overline{AB}$ **H** $\overline{AC}$
**G** $\overline{BC}$ **J** cannot tell **8.** _____

**9.**

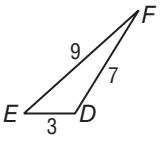

Name the angle with greatest measure in $\triangle DEF$.
**A** $\angle D$ **C** $\angle F$
**B** $\angle E$ **D** cannot tell **9.** _____

**10.** Which theorem compares the sides of the same triangle?
**F** Hinge Theorem **H** Exterior Angle Inequality Theorem
**G** Converse of the Hinge Theorem **J** Triangle Inequality Theorem **10.** _____

**11.** Tisha wants to plant a garden in the widest corner of her triangular backyard. The backyard is bordered by the back of the house that is 50 feet long, fence A that is 27 feet long, and fence B that is 35 feet long. Which corner has the widest measure?
**A** corner between fences A and B
**B** all three corners have the same measure
**C** corner between the back of the house and fence A
**D** corner between the back of the house and fence B **11.** _____

Copyright © Glencoe/McGraw-Hill, a division of The McGraw-Hill Companies, Inc.

# 5 Chapter 5 Test, Form 2A *(continued)*

**12.**

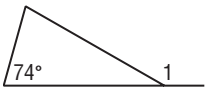

Find the possible values for $m\angle 1$.

**F** $90 > m\angle 1 > 74$ **H** $0 < m\angle 1 < 74$

**G** $180 > m\angle 1 > 74$ **J** $m\angle 1 = 106$ **12.** _____

**13.**

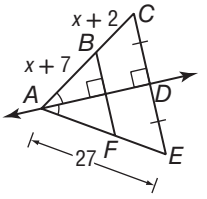

Find the value of $x$.

**A** 9 **C** 27

**B** 11 **D** 32 **13.** _____

**14.** Which is another name for an indirect proof?

**F** proof by deduction **H** proof by inverse

**G** proof by converse **J** proof by contradiction **14.** _____

**15.** Choose the assumption you would make to start an indirect proof of $x < 2$.

**A** $x > 2$ **B** $x \geq 2$ **C** $x = 2$ **D** $x \leq 2$ **15.** _____

**16.** Choose the assumption you would make to start an indirect proof.

**Given:** $\angle 1$ is an exterior angle of $\triangle ABC$.

**Prove:** $m\angle 1 = m\angle B + m\angle C$

**F** $\angle 1$ is not an exterior angle of $\triangle ABC$.

**G** $\angle 1$ is an interior angle of $\triangle ABC$.

**H** $m\angle 1 \neq m\angle B + m\angle C$

**J** $m\angle 1 = m\angle B$ **16.** _____

**17.** Which of the following sets of numbers can be the lengths of the sides of a triangle?

**A** 6, 6, 12 **B** 6, 7, 13 **C** $\sqrt{2}, \sqrt{5}, \sqrt{15}$ **D** 2.6, 8.1, 10.2 **17.** _____

**18.**

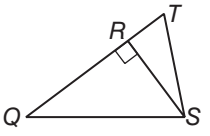

What is the relationship between the lengths of $\overline{QS}$ and $\overline{RS}$?

**F** $QS = RS$ **H** $QS > RS$

**G** $QS < RS$ **J** cannot tell **18.** _____

**19.**

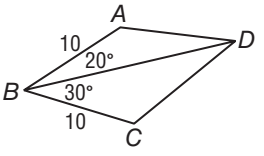

What is the relationship between the lengths of $\overline{DC}$ and $\overline{AD}$?

**A** $DC < AD$ **C** $DC = AD$

**B** $DC > AD$ **D** cannot tell **19.** _____

**20.**

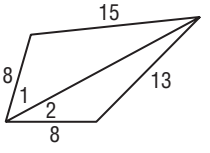

What is the relationship between the measures of $\angle 1$ and $\angle 2$?

**F** $m\angle 1 = m\angle 2$ **H** $m\angle 1 > m\angle 2$

**G** $m\angle 1 < m\angle 2$ **J** cannot tell **20.** _____

**Bonus** $\overline{YW}$ bisects $\angle XYZ$ in $\triangle XYZ$. Point $W$ is on $\overline{XZ}$. If $m\angle XYW = 2x + 18$ and $m\angle ZYW = x^2 - 5x$, find the possible value(s) of $x$. **B:** _____

Copyright © Glencoe/McGraw-Hill, a division of The McGraw-Hill Companies, Inc.